Day 1 Homework: Angles in Circles

Find the measure of the arc or angle indicated. Assume that lines which appear tangent are tangent.

1)

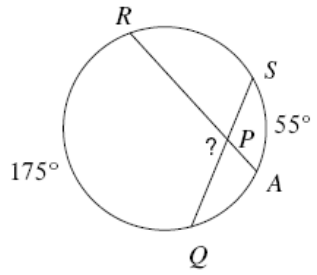

2)

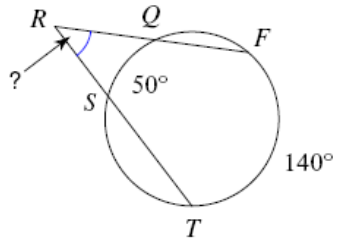

3)

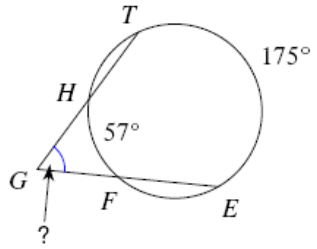

4)

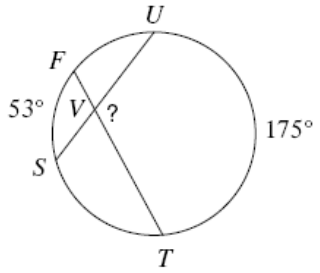

5)

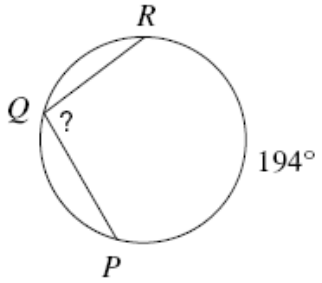

6)

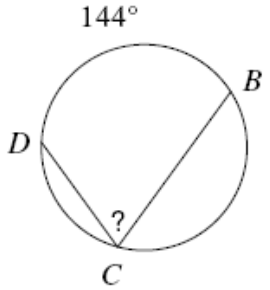

7)

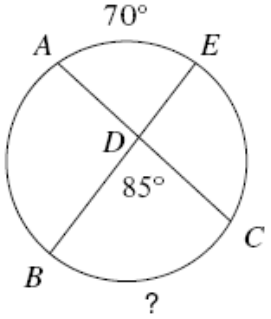

8)

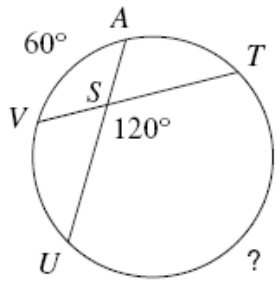

Find the measure of the arc or angle indicated. Assume that lines which appear tangent are tangent.

1)

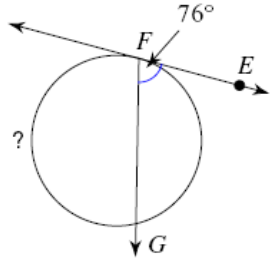

2)

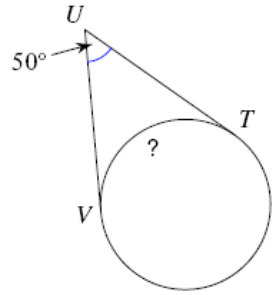

3)

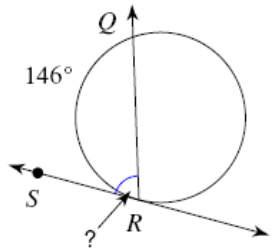

4)

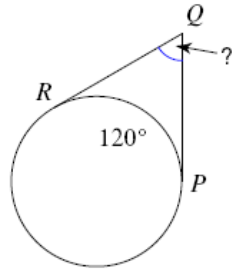

5)

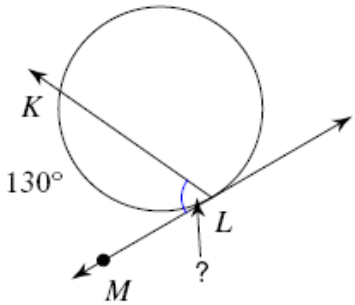

6)

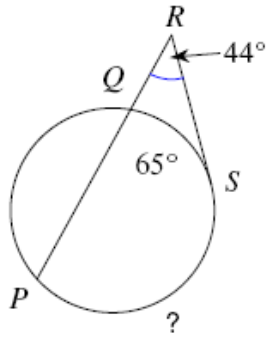

7)

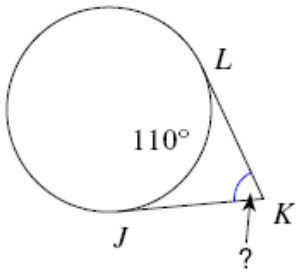

8)

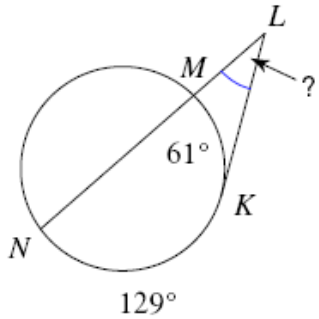